UNIVERSITY OF CAMBRIDGE INTERNATIONAL EXAMINATIONS
General Certificate of Education Advanced Subsidiary Level and Advanced Level

GEOGRAPHY **9696/31**

Paper 3 Advanced Human Options **October/November 2011**

INSERT

1 hour 30 minutes

READ THESE INSTRUCTIONS FIRST

This Insert contains all the Figures and the Table referred to in the questions.

This document consists of **4** printed pages.

IB11 11_9696_31_INSERT/RP
© UCLES 2011

UNIVERSITY of CAMBRIDGE
International Examinations

[Turn over

https://xtremepape.rs/

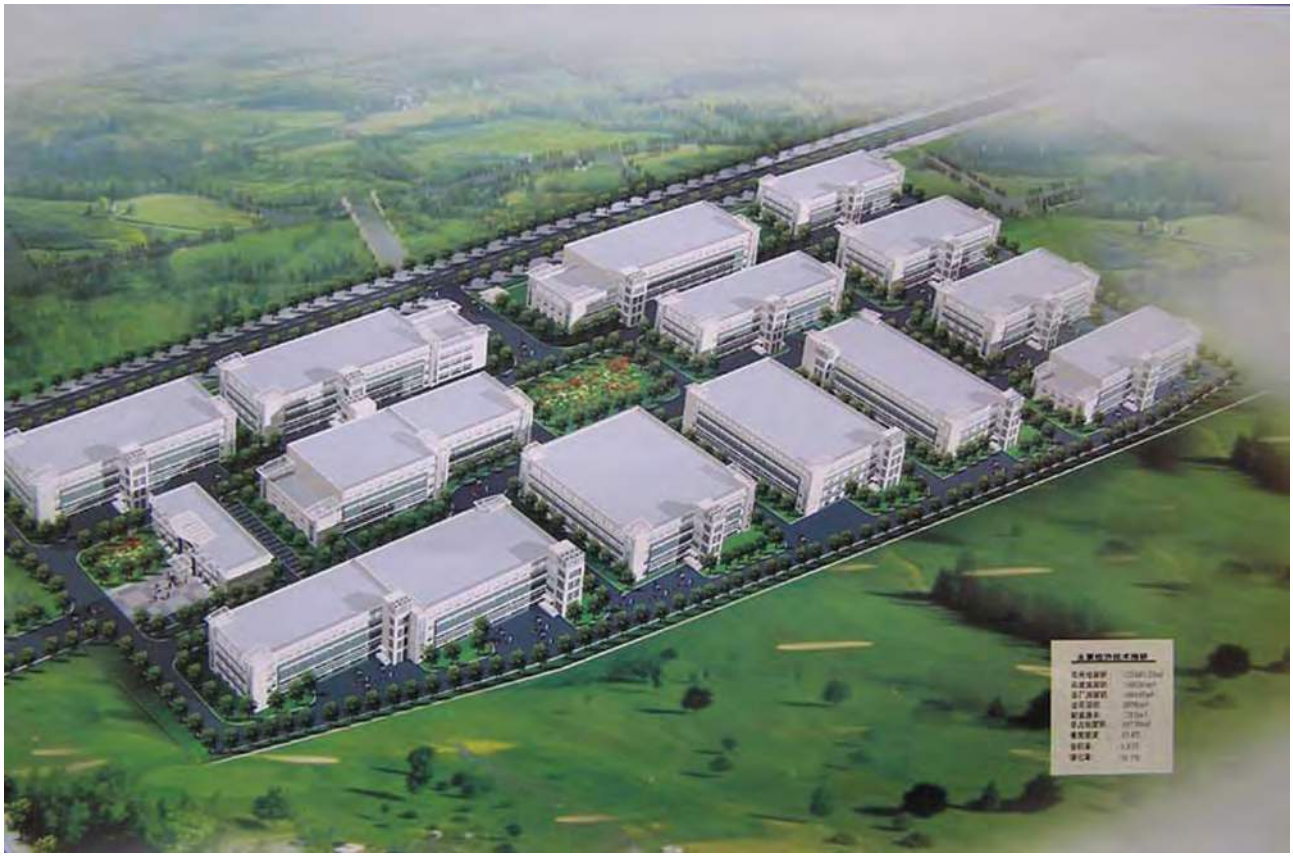

Fig. 1 for Question 2

Artist's impression of an industrial park to be built in China

https://xtremepape.rs/

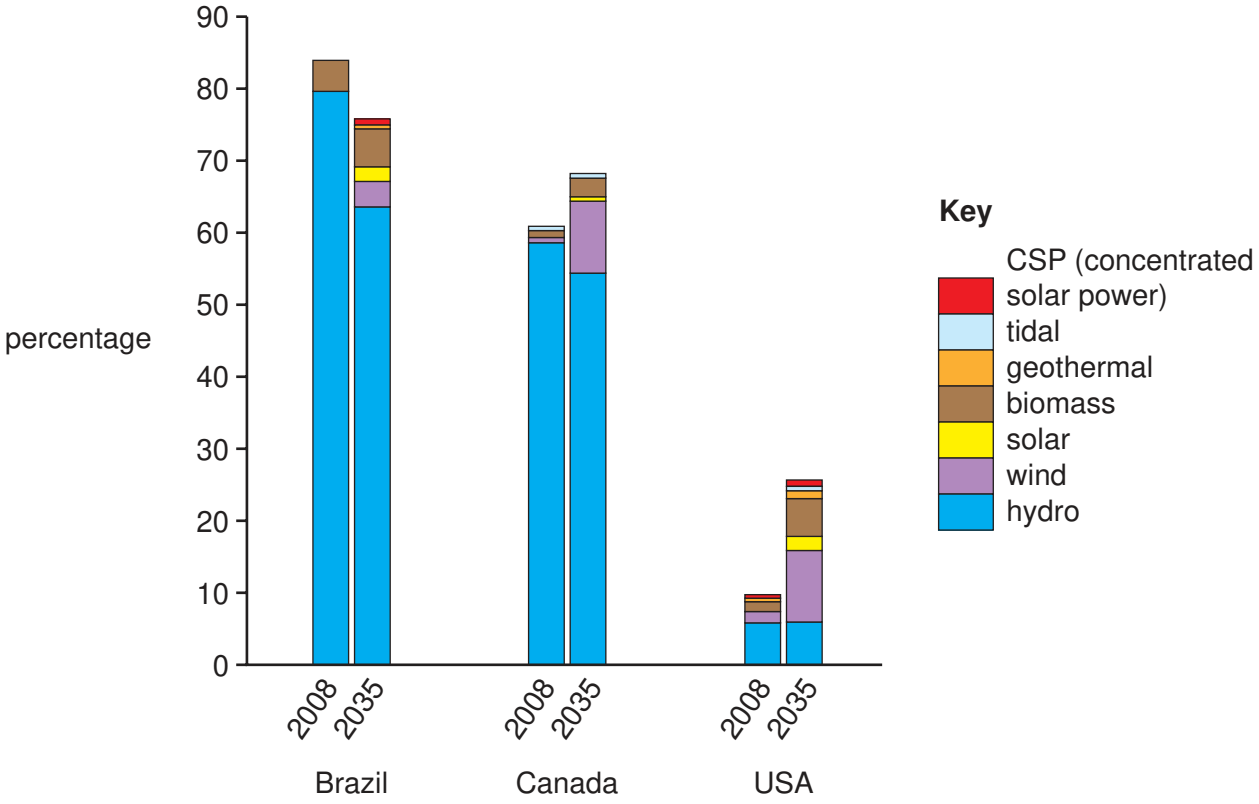

Fig. 2 for Question 3

Contribution of renewable sources of energy to total production of electricity in three selected countries, 2008 and 2035

Table 1 for Question 6

International tourist receipts in US$ millions for four world regions, 1990 to 2005

	1990	1995	2000	2005
Africa	6402	8500	10 503	21 526
Europe	142 885	212 159	232 486	348 263
Americas	69 274	98 439	130 797	144 556
Asia and Pacific	46 474	80 700	90 207	140 765

© UCLES 2011

https://xtremepape.rs/

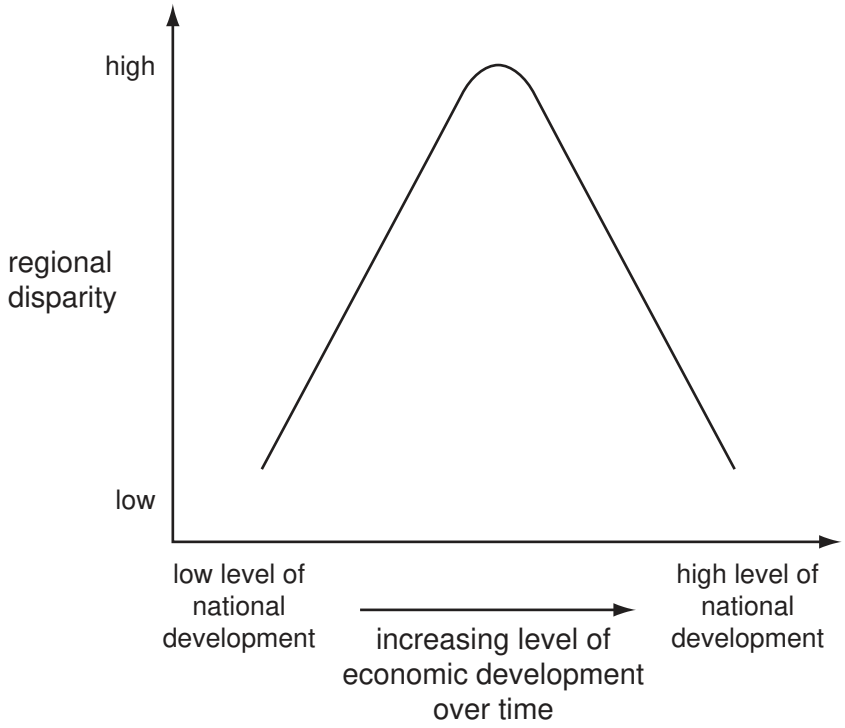

Fig. 3 for Question 8

Changes in the level of regional disparity within a country

Permission to reproduce items where third-party owned material protected by copyright is included has been sought and cleared where possible. Every reasonable effort has been made by the publisher (UCLES) to trace copyright holders, but if any items requiring clearance have unwittingly been included, the publisher will be pleased to make amends at the earliest possible opportunity.

University of Cambridge International Examinations is part of the Cambridge Assessment Group. Cambridge Assessment is the brand name of University of Cambridge Local Examinations Syndicate (UCLES), which is itself a department of the University of Cambridge.

© UCLES 2011

https://xtremepape.rs/